Preliminary Round 1

1st Annual WSMA Math Bowl

May 27, 2011

This test material is copyright © 2011 by the Washington Student Math Association and may not be distributed or reproduced other than for nonprofit educational purposes without the expressed written permission of WSMA. www.wastudentmath.org

Problem 1

A square has sides of length 10, and a circle centered at one of its vertices has radius 10. What is the area of the union of the regions enclosed by the square and the circle?

Copyright © 2011 by the Washington Student Math Association

Problem 2

Arya rolls a fair regular octahedral die marked with the numbers 1 through 8. Then Zach rolls a fair six-sided die. What is the probability that the product of the two rolls is a multiple of 16?

Copyright © 2011 by the Washington Student Math Association

Problem 3

A certain polygon's interior angle measures sum, in total, to 12π radians. What is the product of the number of sides in the polygon and the measure of one exterior angle in radians?

Copyright © 2011 by the Washington Student Math Association

Problem 4

At Mr. Magorium's Wonder Emporium, 3 zeds cost as much as 2 widgets, and 6 widgets cost as much as 4 junkers. How many zeds cost as much as 18 junkers?

Copyright © 2011 by the Washington Student Math Association

Problem 5

How many ways can you arrange the letters in the word HAMMER if the Ms cannot be immediately next to each other?

Copyright © 2011 by the Washington Student Math Association

Problem 6

Evaluate the determinant of the product

$$\begin{bmatrix} 2 & 0 & 1 \\ 3 & 0 & 5 \\ 7 & 4 & 6 \end{bmatrix} \times \begin{bmatrix} 2 & 2 & 7 \\ 2 & 2 & 0 \\ 2 & 2 & 0 \end{bmatrix}.$$

Copyright © 2011 by the Washington Student Math Association

Problem 7

Let f be a function satisfying $f(xy) = \frac{f(x)}{y}$ for all positive real numbers x and y. If $f(500) = 3$, then what is the value of $f(600)$?

Copyright © 2011 by the Washington Student Math Association

Problem 8

Evaluate the sum $25 + 36 + \cdots + 225$.

Copyright © 2011 by the Washington Student Math Association

Problem 9

In triangle ABC, if $AB = AC = 5$ and $\angle BAC = 60°$, what is the area of ΔABC?

Copyright © 2011 by the Washington Student Math Association

Problem 10

A positive 3-digit number is a multiple of 5, its digits sum to 10, and the hundreds digit is one more than the tens digit. Find the hundreds digit.

Copyright © 2011 by the Washington Student Math Association

Extra Problem
(only if needed)

If the sum of a number and its reciprocal is 2, find the sum of the cube of that number and the cube of its reciprocal.

Copyright © 2011 by the Washington Student Math Association